くりさがりのある ひきざん

けいさんしき を といてみよう。

ぷりんと きっず
http://print-kids.net/

- 11 − 6 =
- 15 − 8 =
- 17 − 9 =
- 16 − 8 =
- 13 − 4 =
- 11 − 5 =
- 12 − 4 =
- 14 − 7 =
- 13 − 8 =
- 15 − 7 =
- 11 − 3 =
- 15 − 6 =
- 13 − 5 =
- 16 − 7 =
- 14 − 6 =